INDIAN SCHOOL DARSAIT
2019-20
Revision Worksheet – MATHEMATICS
Shapes and Patterns

Class: I Sec: ……. Date: ……..
Name: …….. Roll No:……

I. Do as directed.

Join these dots with a straight line	Join these dots with a curved line
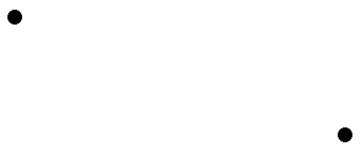	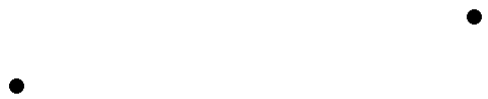

II. Guess my name

I have 4 sides. All the sides are equal. _____	I have 0 sides and 0 corners. _____

III.

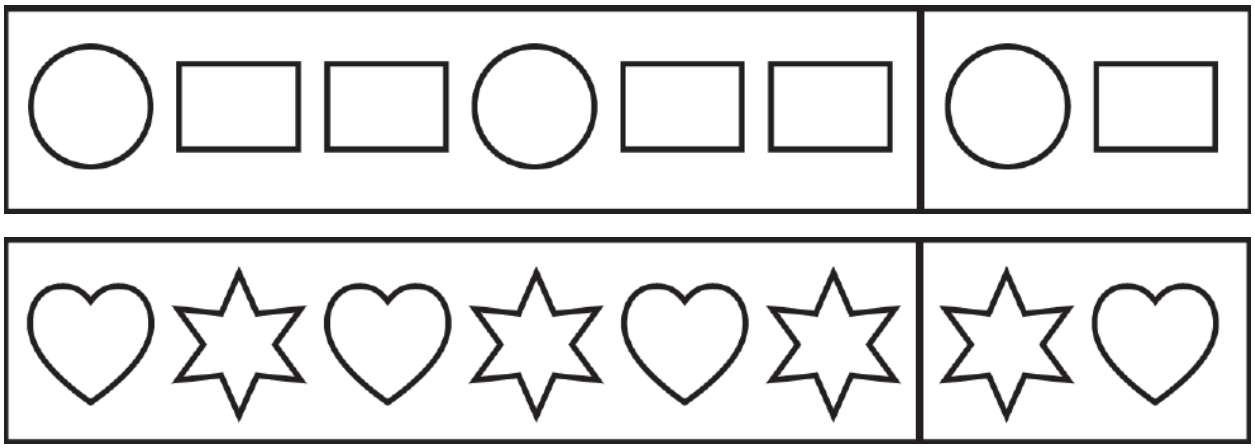

Look at the pattern and colour the shape that comes next.

IV. Identify the shape of the object and write its name with the help of words given below.

Cone, Cylinder, Sphere, Cube	
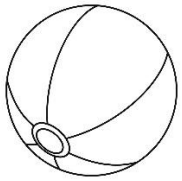	_____
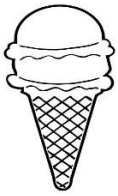	_____
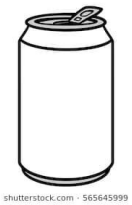	_____
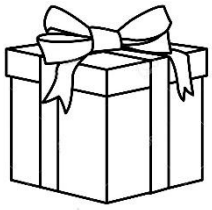	_____

V. Count the shapes and write the number.

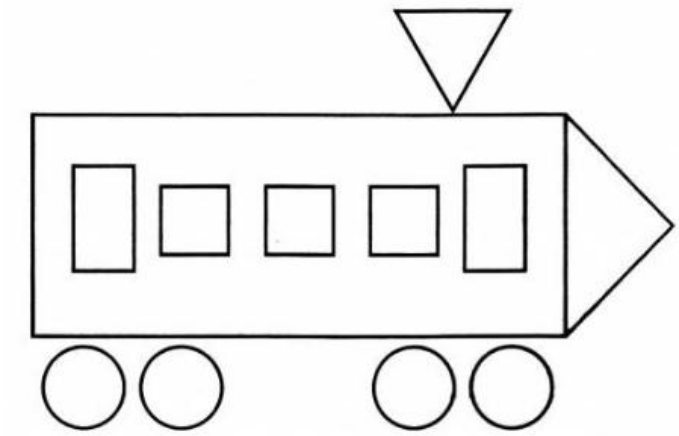	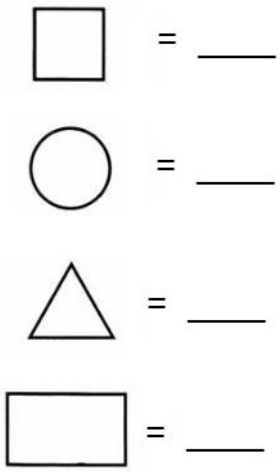 = ____ = ____ = ____ = ____